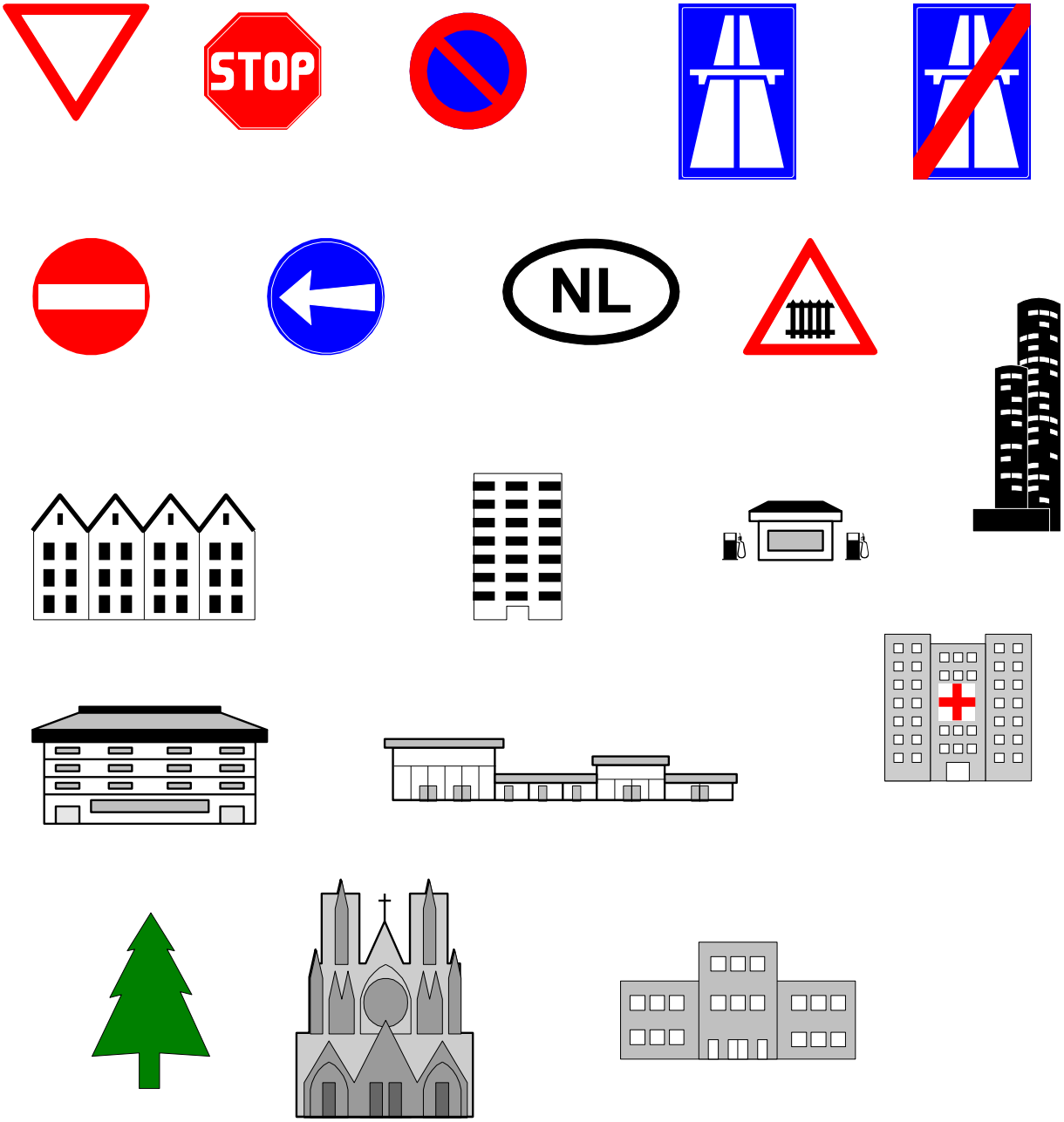

Exercice : **Retrouver, pour chacun de ces dessins, le ou les axes de symétrie.**

CORRIGE – M. QUET

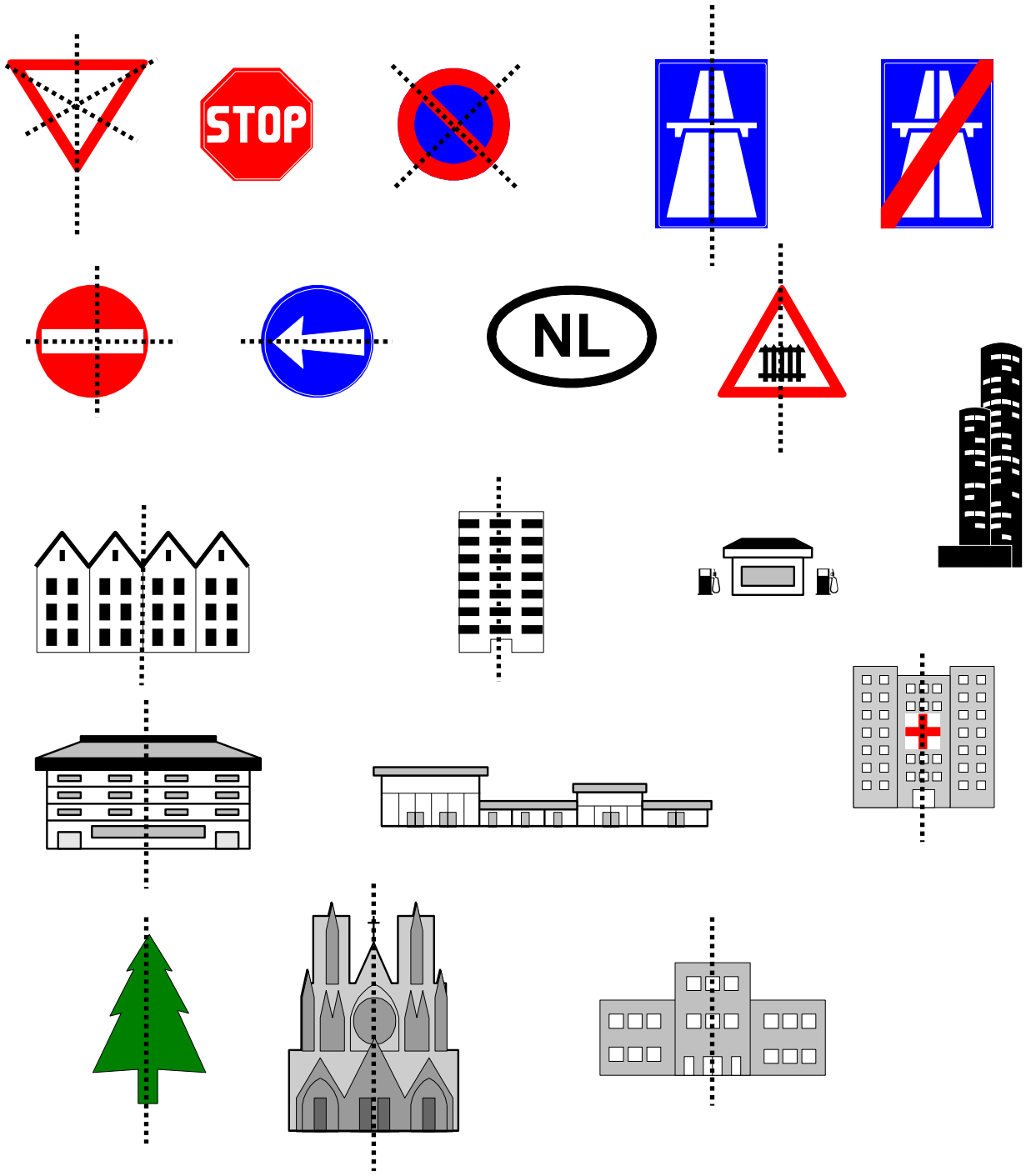